SCIENCE OLYMPIAD FOUNDATION

Techfest IIT Bombay

SOF NATIONAL SCIENCE OLYMPIAD

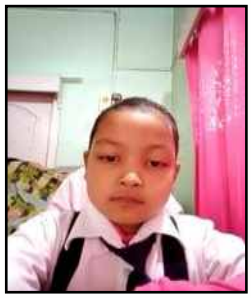

# Certificate of Participation

*This certificate is awarded to* **UNNANYA DAS**

*Class* 02 *Roll no.* AS233102005

*student of* LAKSHYA INTERNATIONAL SCHOOL

NH-15, BETANIJHAR NEAR AIR FORCE STATION, GOROIMARI

TEZPUR, ASSAM

*He / She participated in SOF National Science Olympiad conducted during November 2021 / December 2021 / January 2022 & secured International Rank* 24299

*Regional Rank* 4514 *Zonal Rank* 336 *& School Rank* 5.

New Delhi | Gurugram
April, 2022

Mahabir Singh
*Founder Director*

Dr. Narindra Virmani
*Chairman*

SCIENCE OLYMPIAD FOUNDATION

# SPR

## STUDENT PERFORMANCE REPORT 2021-22

An Indepth Analysis of Student's Subject Knowledge

**School Code:** **AS2331** **Class: 02**

**Roll No.:** AS233102005

**Student's Name:** UNNANYA DAS

**School Name :** LAKSHYA INTERNATIONAL SCHOOL TEZPUR, ASSAM

Techfest™ IIT Bombay

NSO

SOF NATIONAL SCIENCE OLYMPIAD

SCIENCE OLYMPIAD FOUNDATION
Plot 99, First Floor, Sector 44,
Gurugram-122 003 (HR) Telefax: 0124-4951200
Website: www.sofworld.org | E-mail: info@sofworld.org
Regd. Office: 406, Taj Apt., Ring Road, New Delhi-110 029

# CONTENTS


| TOPIC | PAGE |
|---|---|
| Letter to Parents | 3 |
| Performance Analysis | 4 |
| Topic Wise Analysis | 5 |
| Question Wise Analysis | 6-7 |
| Student v/s Class Performance | 8 |
| Average Marks Analysis | 9 |
| Year Wise Analysis | 9 |
| Brief on SOF | 10 |

**Dear Parents,**

## STUDENT PERFORMANCE REPORT- SOF NSO – 2021-22

Congratulations on your child's participation in the **SOF National Science Olympiad** conducted during November, 2021 / December, 2021 / January, 2022. The SOF NSO is conducted annually by SOF, organizer of the World's Biggest Olympiad Exams.

Please find enclosed the Student Performance Report (S.P.R.) of your ward for SOF NSO.

This Performance Report provides the following analysis:

- It details the performance of the student in SOF National Science Olympiad and provides question wise answers given by the student.
- It identifies the "LEARNING GAPS" of the student in Science and shares topics/areas in which the student needs to improve domain knowledge / subject understanding.
- It compares the student's performance with peer group of students to assist in understanding her/his subject knowledge vis-à-vis other students across the school/city/state/globe and identifies topics/areas requiring focussed efforts.
- It traces the performance of the student over the past several years (during which the student has appeared in SOF Olympiads) and highlights progress made versus his/her peer group.

I wish you and your child all the best and pray that you utilize your energies and time in consonance with your mission and achieve academic success.

***With Best Wishes,***
Mahabir Singh
*Founder Director*

# PERFORMANCE ANALYSIS

| CURRENT YEAR'S PERFORMANCE | |
|---|---|
| N.S.O. 2021-22 | |
| **Roll No :** AS233102005 | **REGION :** EAST |
| **SCHOOL NAME :** LAKSHYA INTERNATIONAL SCHOOL | **ZONE :** NORTH EAST ZONE |
| **CITY :** TEZPUR | **COUNTRY :** INDIA |
| **STATE :** ASSAM | |

**Award Won :** Participation Certificate and Student Performance Report

- **Maximum Marks** : 40
- **Marks Scored** : 24
- **Percentile Score** : 12.36
- **School Rank** : 5
- **City Rank** : 21
- **Zonal Rank** : 336
- **Regional Rank** : 4514
- **International Rank** : 24299

| MARKS COMPARISON | | |
|---|---|---|
| **Marks Scored by You** | : | 24 |
| **Highest Marks Scored in Your Class** | : | 33 |
| **Highest Marks Scored in Your City** | : | 37 |
| **Highest Marks Scored in Your Zone** | : | 40 |
| **Highest Marks Scored in Your Region** | : | 40 |
| **Highest Marks Scored Internationally** | : | 40 |

# TOPIC WISE ANALYSIS

| S.NO. | SECTION NAME | TOTAL MARKS (In Section) | MARKS SCORED (In Section) | PERCENTAGE | GRADE | DESCRIPTION |
|---|---|---|---|---|---|---|
| 1. | Logical Reasoning | 05 | 2 | 40 | D | Needs Improvement |
| 2. | Science | 25 | 18 | 72 | B+ | VERY GOOD |
| 3. | Achievers Section | 10 | 4 | 40 | D | Needs Improvement |
| | **Total** | **40** | **24** | **60** | **C+** | **FAIR** |

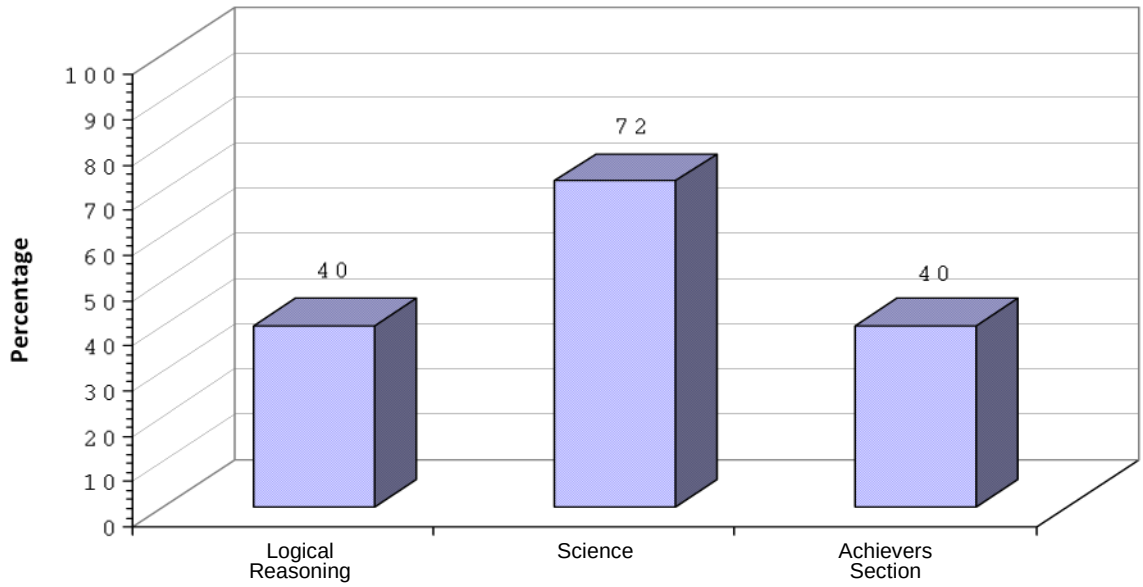


| Percentage | Grade | Description |
|---|---|---|
| 91-100% | A+ | Outstanding |
| 81-90% | A | Excellent |
| 71-80% | B+ | Very Good |
| 61-70% | B | Good |

| Percentage | Grade | Description |
|---|---|---|
| 51-60% | C+ | Fair |
| 41-50% | C | Average |
| 0-40% | D | Needs Improvement |



**Roll No: AS233102005**

# QUESTION WISE ANALYSIS

| Q.NO. | QUESTIONS | CORRECT ANSWER | YOUR ANSWER CORRECT/WRONG | CORRECT ANSWER % |
|---|---|---|---|---|
| | **SECTION: LOGICAL REASONING** | | | |
| 1 | There is a certain relationship between pair of figures on either side of ::. Identify the relationship on left pair and find the missing figure. ? | A | ✗ | 80.00 |
| 2 | If "" "" is called "" "", "" "" is called "" "" and """" is "" "", then _____ is used to wear in ears. | A | ✗ | 63.30 |
| 3 | Sameer has . Which of the following items can he buy? | D | ✓ | 95.95 |
| 4 | Study the given patterns carefully and tell the number of candles in Pattern 6. | D | ✓ | 90.10 |
| 5 | There are _____ more straight lines than circles in the given figure. | B | ✗ | 56.08 |
| | **SECTION: SCIENCE** | | | |
| 6 | Which of the following rocks was used for making the Taj Mahal? | C | ✓ | 90.00 |
| 7 | Raj and his family were celebrating Diwali in their house. Accidentally a fire broke out in the kitchen area. Who among the following can be of immediate help in this situation? | D | ✗ | 92.97 |
| 8 | Which of the following fibres is obtained from a fruit? | A | ✗ | 52.35 |
| 9 | Select the option that correctly arranges the given planets in order of their distance from the Sun (Starting from the farthest to nearest). | C | ✗ | 54.58 |
| 10 | Look at the given classification table. Select the option that correctly identifies the headings X and Y. | A | ✓ | 91.74 |
| 11 | The road sign shown in the given picture means _____. | C | ✓ | 93.04 |
| 12 | Which of the following animals does NOT carry load for us? | D | ✓ | 97.69 |
| 13 | Unscramble the given groups of letters and select the option that gives the name of a wild animal that bleats. | A | ✗ | 46.71 |
| 14 | All bones in the body join together to form _____ and the place where two or more bones meet is called _____. . | D | ✓ | 76.67 |
| 15 | Which of the following activities is safe? | B | ✓ | 95.86 |
| 16 | Select the correct option to complete the given analogy. | A | ✓ | 95.92 |
| 17 | From which of the following sources of water, underground water is obtained? | C | ✓ | 87.80 |
| 18 | The different features of the Earth's surface are called landforms. The flat land areas used for growing crops are called _____ and the high landforms which are usually in the form of peaks are called | C | ✓ | 86.57 |
| 19 | Which of the following is a correct safety rule? | A | ✓ | 92.08 |
| 20 | The object shown in the picture is a/an _____ means of communication. | A | ✓ | 88.31 |
| 21 | Which of the following road signs shows men at work? | C | ✓ | 94.28 |
| 22 | Select the odd one out on the basis of eating habit. | B | ✗ | 12.50 |
| 23 | Few parts of a plant are labelled in the given picture. From which of the following parts is cotton fibre obtained? | C | ✗ | 39.57 |
| 24 | Which of the following is NOT among the seven colours of rainbow? | A | ✓ | 93.10 |
| 25 | The road sign shown in the given picture means _____. | A | ✓ | 91.35 |



Roll No: AS233102005

# QUESTION WISE ANALYSIS

| Q.NO. | QUESTIONS | CORRECT ANSWER | YOUR ANSWER CORRECT/WRONG | CORRECT ANSWER % |
|---|---|---|---|---|
| **SECTION: SCIENCE** | | | | |
| 26 | Select the option that completes the given analogy. | A | ✓ | 82.64 |
| 27 | Select the option that can complete the given table. | C | ✓ | 80.32 |
| 28 | Diwali is the festival of lights and it is believed that on this day Lord Rama returned to Ayodhya after 14 years of exile. Who accompanied Lord Rama in the forest during his exile? | C | ✓ | 79.63 |
| 29 | Select the INCORRECT statement regarding fruits. | B | ✓ | 64.62 |
| 30 | How are Kanika and Amyra related? | A | ✗ | 82.67 |
| **SECTION: ACHIEVERS' SECTION** | | | | |
| 31 | Study the given relationship based on the type of food group and select the option that satisfies the same type of relationship. | B | ✗ | 65.45 |
| 32 | Names of four indoor games are hidden in the given puzzle. Solve the puzzle and select the game whose name is NOT hidden in it. | C | ✓ | 85.31 |
| 33 | Study the given flow chart and select the option that identifies any three among P, Q, R and S correctly. | C | ✓ | 29.93 |
| 34 | Names of how many oil-yielding plants are hidden in the given word grid? | A | ✗ | 50.75 |
| 35 | Refer to the given flow chart and select the option that correctly identifies any two among W, X, Y and Z. | D | ✗ | 37.02 |

**Total Marks: 40 Questions in Achievers section carry two marks each and all other questions carry one mark each.**



**Roll No: AS233102005**

# STUDENT V/S CLASS PERFORMANCE

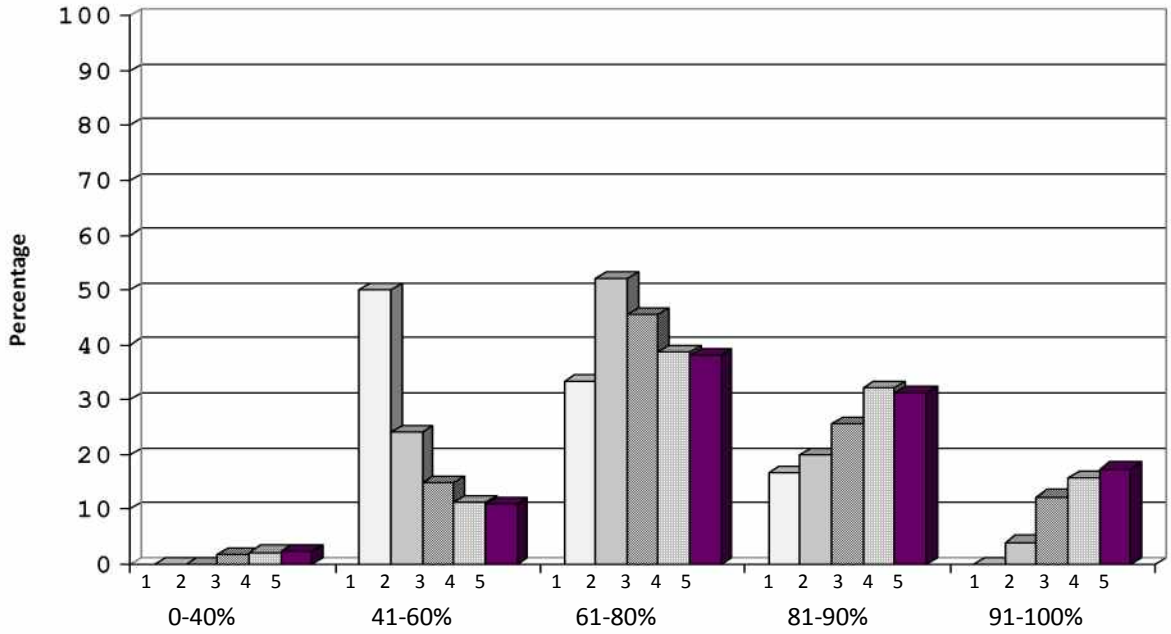

| | |
|---|---|
| **Maximum Marks** | 40 |
| **Marks Scored** | 24 |
| **Percentage** | 60.00 |

| S.NO. | Marks Percentage Break-Up | 0-40% | 41-60% | 61-80% | 81-90% | 91-100% |
|---|---|---|---|---|---|---|
| 1. | % of Student In Your Class | 0.00 | 50.00 | 33.33 | 16.67 | 0.00 |
| 2. | % of Student in Your City | 0.00 | 24.00 | 52.00 | 20.00 | 4.00 |
| 3. | % of Student in Your Zone | 1.69 | 14.94 | 45.54 | 25.54 | 12.29 |
| 4. | % of Student in Your Region | 2.22 | 11.24 | 38.61 | 32.11 | 15.82 |
| 5. | % of Student Internationally | 2.27 | 10.88 | 38.16 | 31.29 | 17.40 |

↓
**You are Here**

**Roll No: AS233102005**

# AVERAGE MARKS ANALYSIS

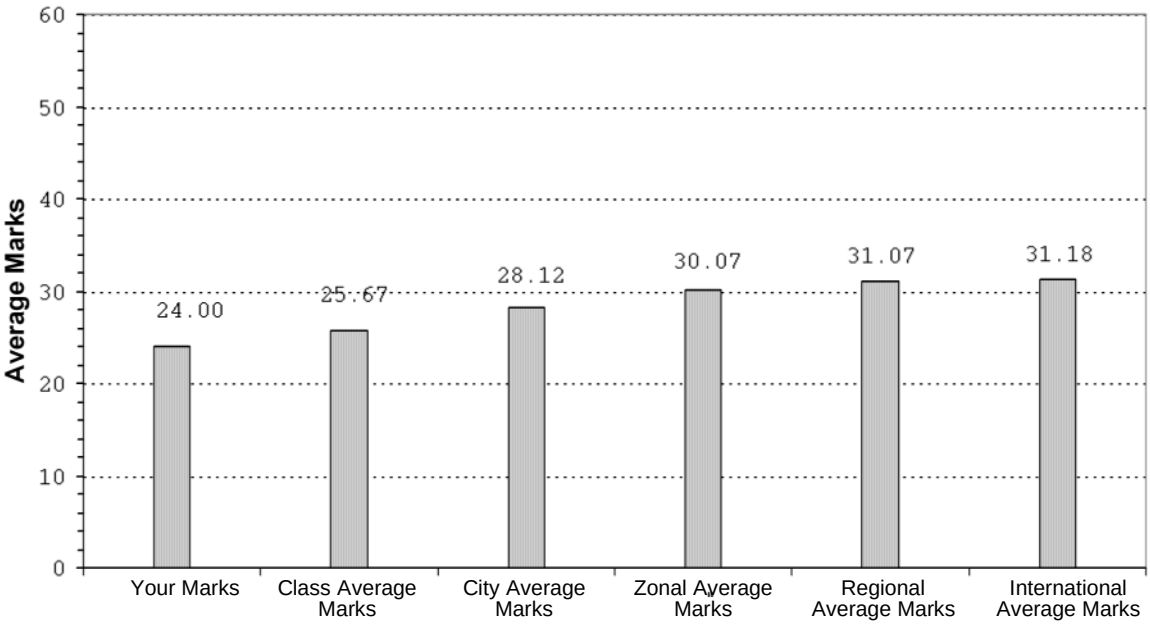

| Description | Average Marks |
|---|---|
| Your Marks | 24.00 |
| Average Marks in Your Class | 25.67 |
| Average Marks in Your City | 28.12 |
| Average Marks in Your Zonal | 30.07 |
| Average Marks in Your Region | 31.07 |
| Average Marks Internationally | 31.18 |

## YEAR WISE ANALYSIS

## PAST 10 YEARS PERFORMANCE COMPARISON

**Event Name: SOF-NSO (National Science Olympiad)**

| Year | Class | School Rank | City Rank | Zonal Rank | Regional Rank | International Rank |
|---|---|---|---|---|---|---|
| 2012-13 | Not Participated | | | | | |
| 2013-14 | Not Participated | | | | | |
| 2014-15 | Not Participated | | | | | |
| 2015-16 | Not Participated | | | | | |
| 2016-17 | Not Participated | | | | | |
| 2017-18 | Not Participated | | | | | |
| 2018-19 | Not Participated | | | | | |
| 2019-20 | Not Participated | | | | | |
| 2020-21 | Not Participated | | | | | |
| 2021-22 | 02 | 5 | 21 | 336 | 4514 | 24299 |

**Data provided is for the Years' in which student appeared in NSO exam & as available in records.**



**Roll No: AS233102005**

**Science Olympiad Foundation,**

a brainchild of leading academicians, scientists and media persons, was set up many years ago with the objectives of promoting interest in and identifying, nurturing and rewarding young talent in different academic subjects. This is set to be achieved through competitive exams, seminars and workshops, etc.

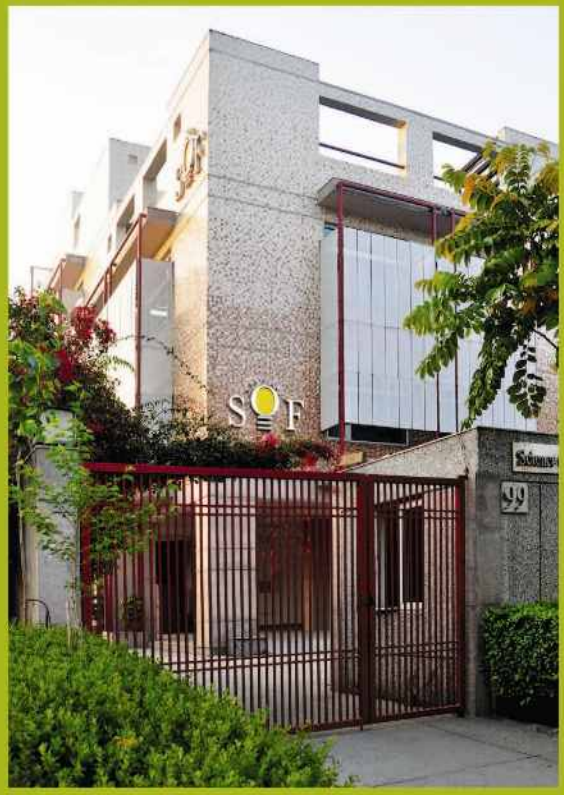


## SOF CONDUCTS THE FOLLOWING SEVEN OLYMPIAD EXAMS:

SOF International General Knowledge Olympiad
SOF International English Olympiad
SOF National Science Olympiad
SOF International Mathematics Olympiad
SOF National Cyber Olympiad
SOF International Social Studies Olympiad
SOF International Commerce Olympiad

SOF has been partnering with leading organizations across the globe to add value to its Olympiad exams. Some of the organizations to have partnered SOF are The British Council, Tata Consultancy Services (TCS), The Ministry of Corporate Affairs through The ICSI, Techfest IIT Bombay, Wipro, LG, EFLU, Star Sports and National University of Singapore, among others.

Techfest IIT Bombay

ICSI THE INSTITUTE OF Company Secretaries of India भारतीय कम्पनी सचिव संस्थान PRESENTS

IGKO SOF INTERNATIONAL GENERAL KNOWLEDGE OLYMPIAD

IEO SOF INTERNATIONAL ENGLISH OLYMPIAD

NSO SOF NATIONAL SCIENCE OLYMPIAD

IMO SOF INTERNATIONAL MATHEMATICS OLYMPIAD

NCO SOF NATIONAL CYBER OLYMPIAD

ISSO SOF INTERNATIONAL SOCIAL STUDIES OLYMPIAD

ICO SOF INTERNATIONAL COMMERCE OLYMPIAD

SOF SCIENCE OLYMPIAD FOUNDATION

Plot 99, First Floor, Sector 44,
Gurugram-122 003 (HR) Telefax: 0124-4951200
Website: www.sofworld.org | E-mail: info@sofworld.org
Regd. Office: 406, Taj Apt., Ring Road, New Delhi-110 029